# Name: _____

Count the toys in each box. Then, draw the same number circles as each toy in each empty box.

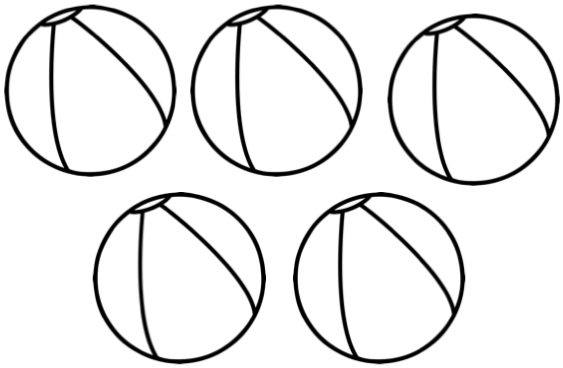

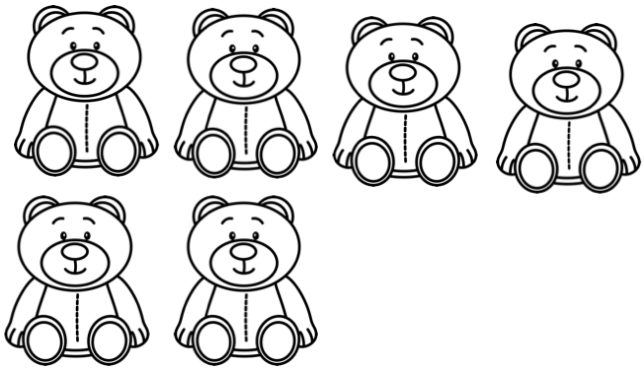

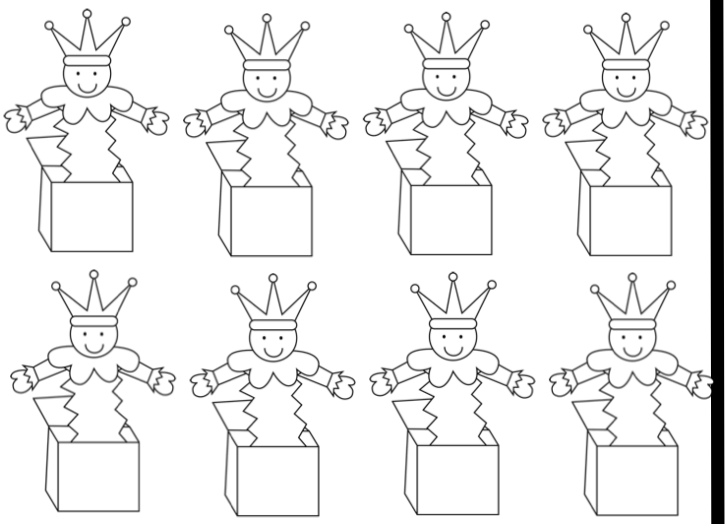

Name: _____

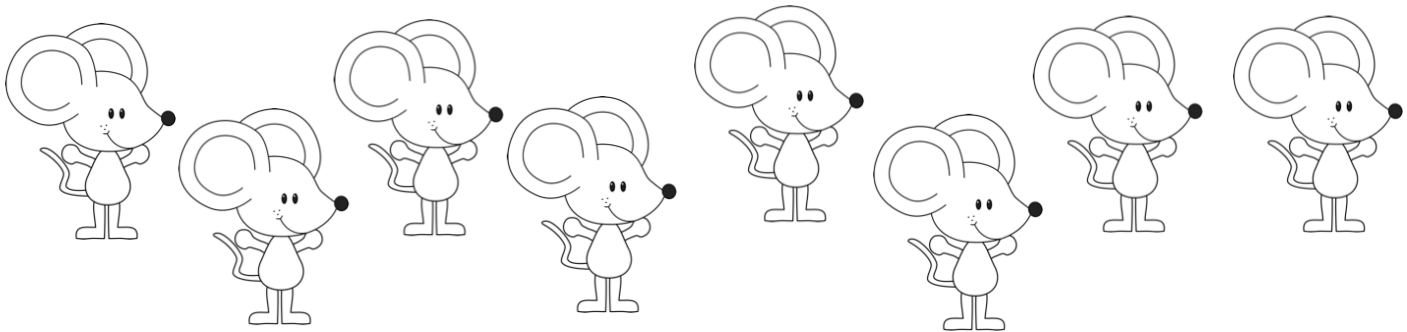

How many mice? ☐

Draw a piece of cheese for every mouse and 1 more.

How many pieces of cheese? ☐

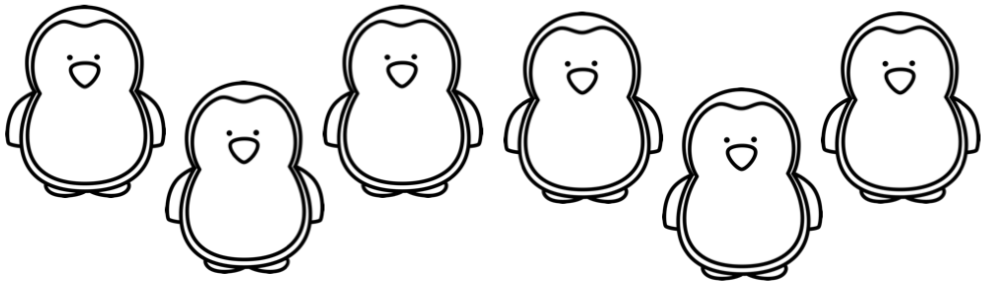

How many penguins? ☐

Draw a fish for every penguin and 1 more.

How many fish? ☐

# Name: _____

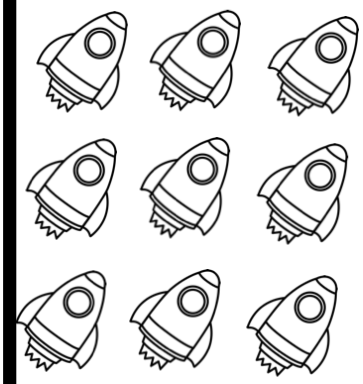

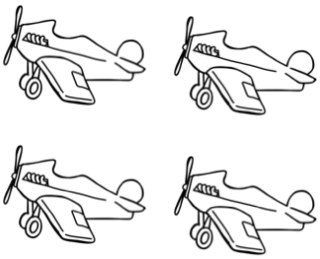

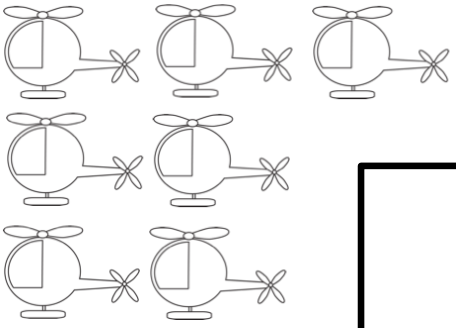

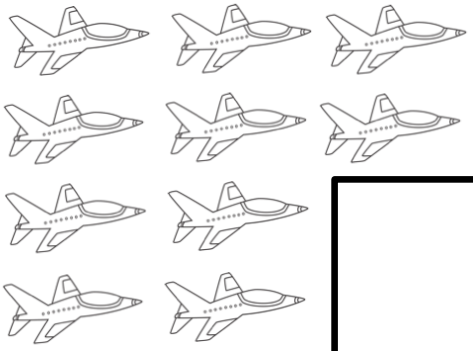

Count each set of objects. Write how many. Draw a set of circles that is 1 less. Write how many circles.

# Name: _____

Count the objects. Write how many. Complete each sentence to compare the numbers.

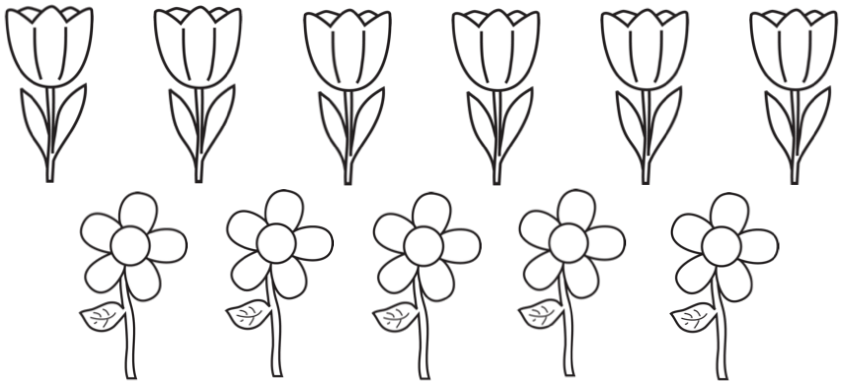

_____ is more than _____.

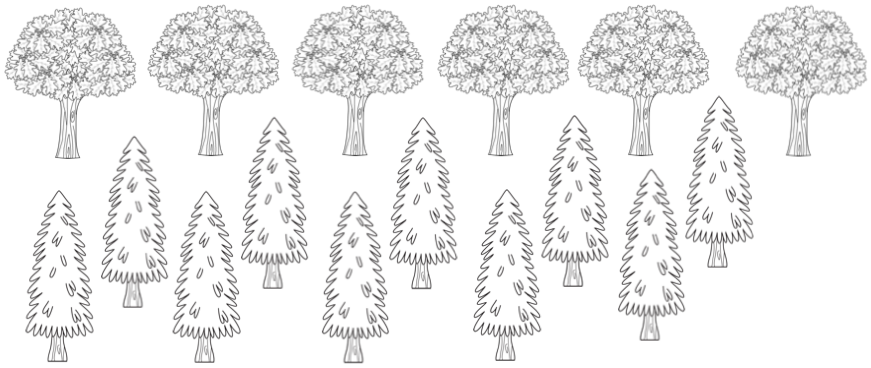

_____ is more than _____.

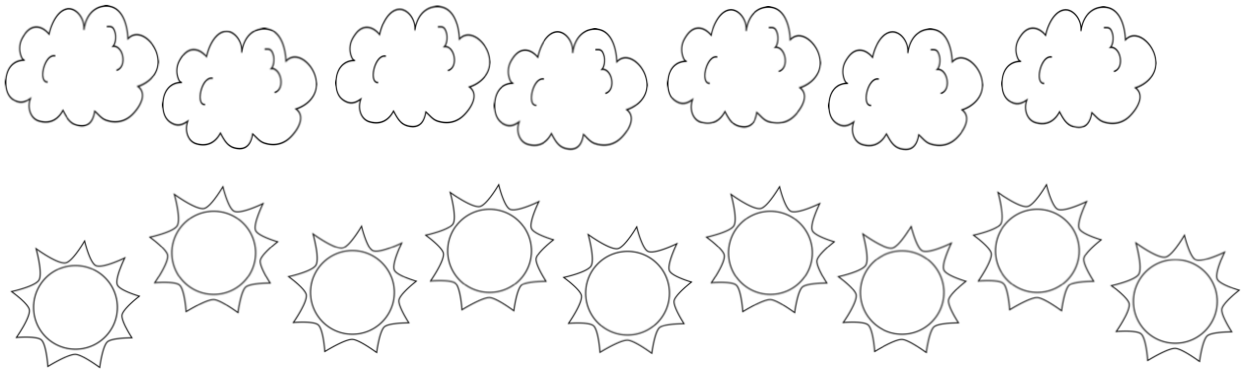

_____ is more than _____.

# Name: _____

Count the objects. Write how many. Complete each sentence to compare the numbers.

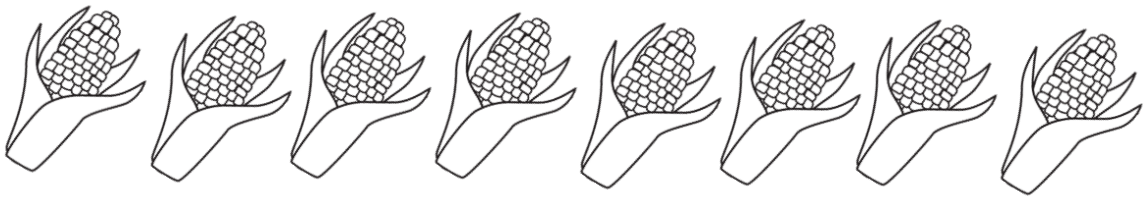

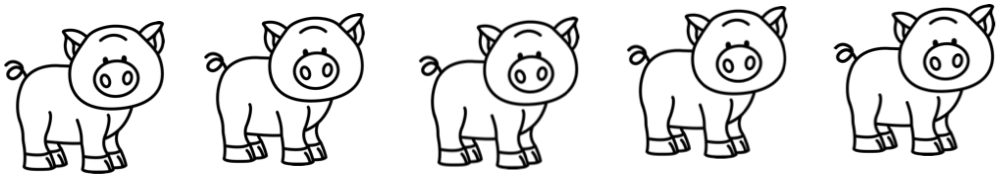

_____ is less than _____.

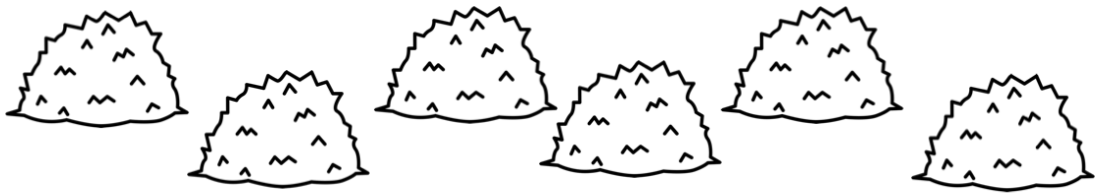

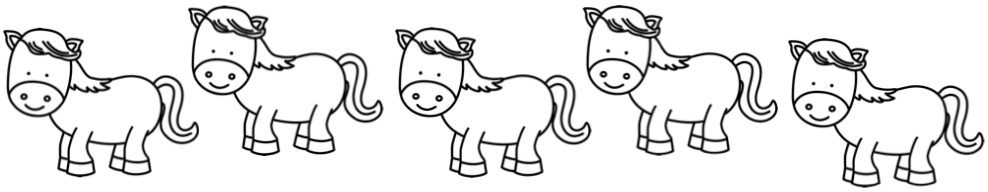

_____ is less than _____.

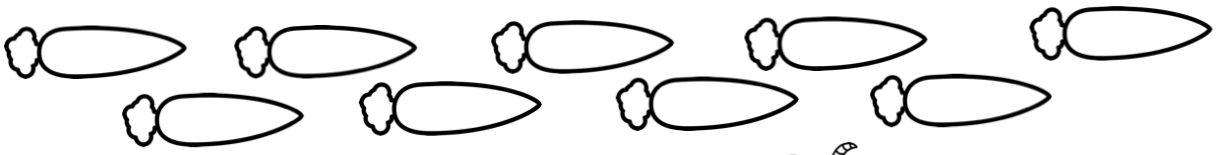

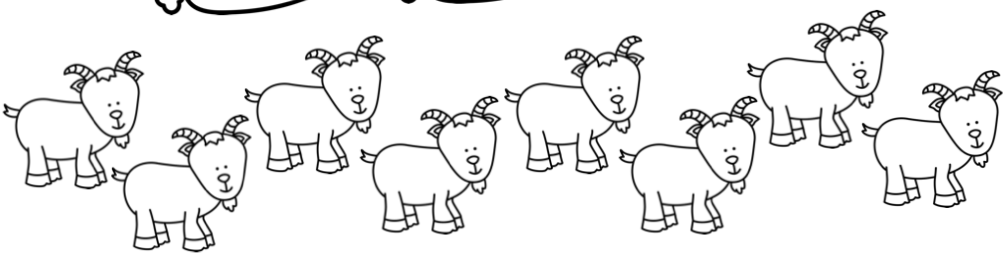

_____ is less than _____.